Table of Contents

Practice Numbers	Skill(s) Covered	Page(s)
1	Identifying Parts	4
2, 3	Identifying Equal Parts	5–6
4	More Equal Parts	7
5, 6	Identifying Shaded Parts	8–9
7, 8	Writing Fractions	10–11
9	More Writing Fractions	12
10, 11	Naming Proper Fractions as Part of a Whole	13–14
12	Shading Parts	15
13	Writing Fractions Using Numbers and Words	16
14	Naming Proper Fractions as Part of a Set	17
15	Finding the Largest Fraction	18
16, 17	Ordering Fractions	19–20
18, 19, 20	Identifying Fractions Using a Number Line	21–23
21, 22, 23	Adding Fractions with Like Denominators	24–26
24, 25, 26	Subtracting Fractions with Like Denominators	27–29
27	Adding and Subtracting Fractions with Like Denominators	30
28, 29, 30	Comparing Fractions	31–33
31	Naming and Comparing Fractions	34
32, 33	Finding Equal Sets	35–36
34	Finding Part of a Whole	37
35, 36	Representing Money as Fractions	38–39
37	Graphing Fractions	40
Tests 1–5	Cumulative Mixed-Practice Review	41–45

Additional Resources

• Introduction (page 3) • Answer Sheet (page 46) • Answer Key (pages 47–48)

 ©Teacher Created Resources

Introduction

The old adage "practice makes perfect" can really hold true for children and their education. The more practice a child has with concepts being taught in school, the more success they are likely to find. For many parents, knowing how to support their child's learning can be frustrating. This book is designed to eliminate the guesswork for parents using it at home while also being a valuable resource for educators using it in the classroom.

Here's how: Grade 3 students need a certain set of skills in order to be able to understand and work with fractions. *Practice Makes Perfect: Fractions* covers the following skills:

- identifying fractions
- adding and subtracting fractions with like denominators
- writing fractions
- naming proper fractions as part of a whole or as part of a set
- comparing fractions
- finding equal sets
- writing fractions using numbers and words
- finding part of a whole
- representing money as fractions
- finding the largest fraction
- graphing and ordering fractions

Inside This Resource

Practice Pages (pages 4 to 40)—There are 37 practice pages organized sequentially so that children can build their knowledge from more basic skills to higher-level math skills.

Practice Tests (pages 41–45)—These 5 mixed-skills practice tests are given in a multiple-choice format designed to prepare students for the standardized tests administered in schools.

Answer Sheet (page 46)—This optional sheet provides a similar format to those found on standardized tests. This "bubble-in" answer sheet can be used in the classroom or at home.

Answer Key (pages 47–48)—This comprehensive key provides the answers for all of the practice pages and the practice tests.

Helpful Tips

- Keep practice sessions short, positive, and constructive.
- Help with instructions. Consider asking your child to underline or repeat what they are being asked to find or solve.
- Provide extra guidance and support in the areas in which your child is struggling. Look for ways to apply these skills to real-life situations.

Name: _____

The top number of the fraction is the **numerator**. It tells how many parts are needed or used. The bottom number of the fraction is the **denominator**. It tells the total number of parts.

Write the fraction that tells how many are shaded. The first one has been done for you.

1.

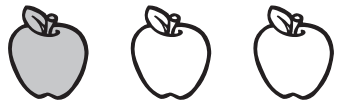

(1 of 3 apples are shaded.)

$\frac{1}{3}$

2.

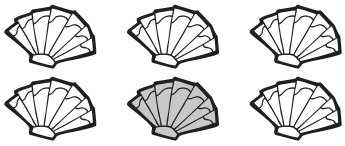

_____

3.

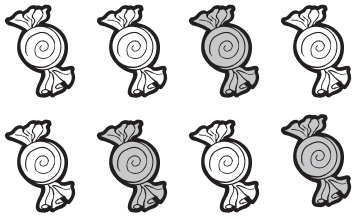

_____

4.

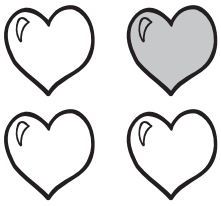

_____

5.

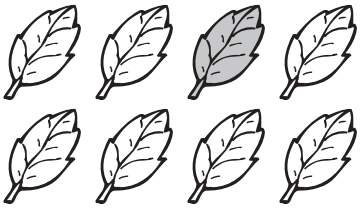

_____

6.

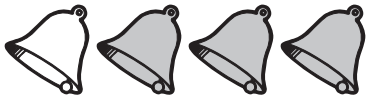

_____

7.

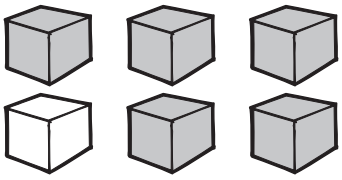

_____

8.

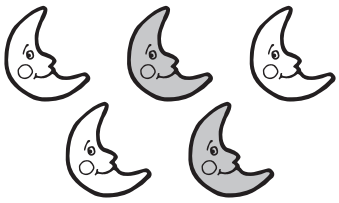

_____

9.

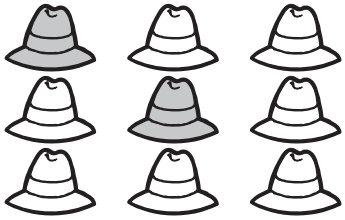

_____

10.

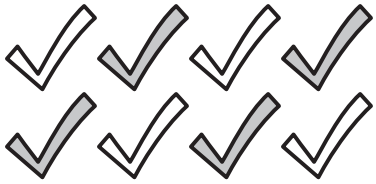

_____

11.

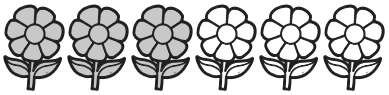

_____

12.

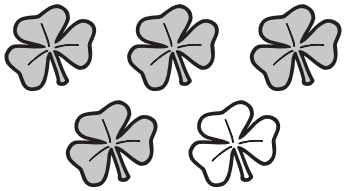

_____

 ©Teacher Created Resources

Name: _____

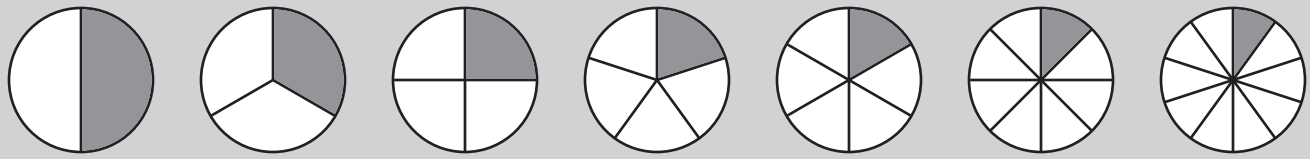

$\frac{1}{2}$	$\frac{1}{3}$	$\frac{1}{4}$	$\frac{1}{5}$	$\frac{1}{6}$	$\frac{1}{8}$	$\frac{1}{10}$
one-half (halves)	one-third (thirds)	one-fourth (fourths)	one-fifth (fifths)	one-sixth (sixths)	one-eighth (eighths)	one-tenth (tenths)

Write the fraction two ways—using numbers and words. The first one has been done for you.

1.

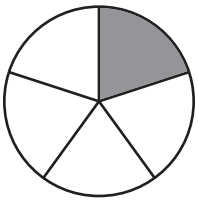

$\frac{1}{5}$

one-fifth

2.

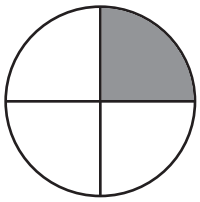

3.

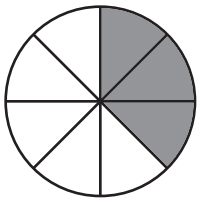

4.

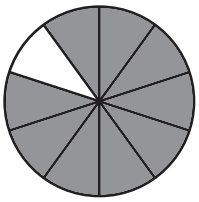

5.

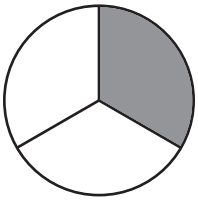

6.

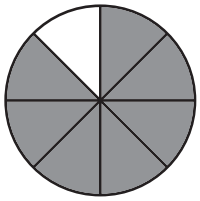

7.

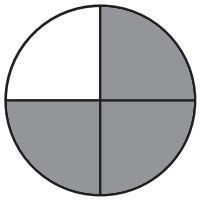

8.

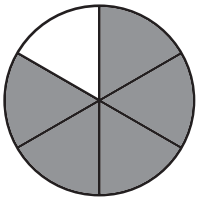

9.

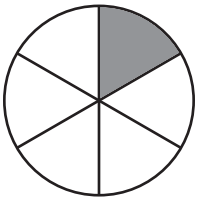

10.

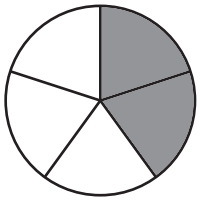

11.

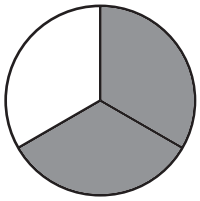

12.

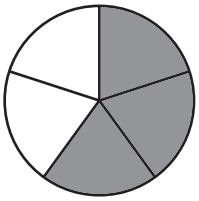

 ©Teacher Created Resources

Name: _____

Shade to show the correct fraction. Then use the symbols **>** (greater than) or **<** (less than) to compare the two fractions. The first one has been done for you.

1.

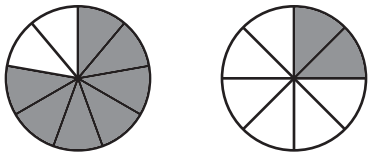

$\frac{7}{9}$ > $\frac{2}{8}$

2.

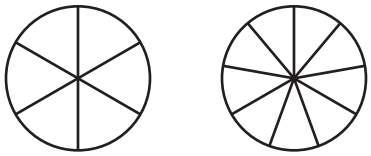

$\frac{3}{6}$ ◯ $\frac{6}{9}$

3.

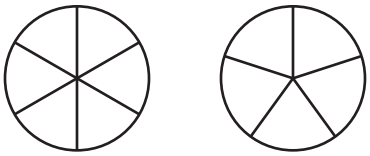

$\frac{2}{6}$ ◯ $\frac{2}{5}$

4.

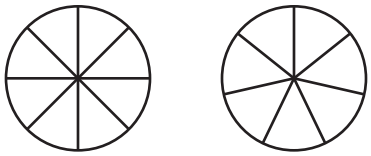

$\frac{6}{8}$ ◯ $\frac{6}{7}$

5.

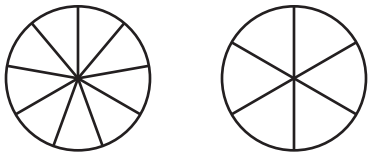

$\frac{4}{9}$ ◯ $\frac{5}{6}$

6.

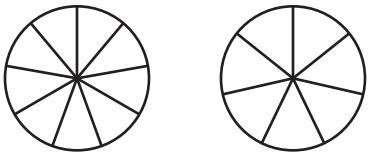

$\frac{2}{9}$ ◯ $\frac{1}{7}$

7.

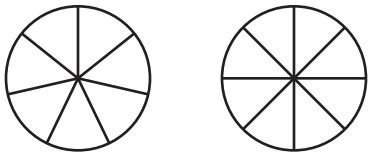

$\frac{5}{7}$ ◯ $\frac{4}{8}$

8.

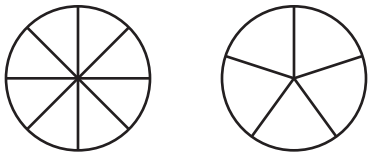

$\frac{1}{8}$ ◯ $\frac{3}{5}$

9.

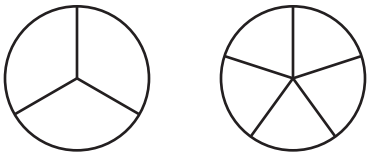

$\frac{1}{3}$ ◯ $\frac{4}{5}$

10.

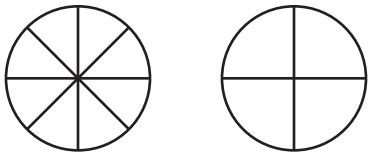

$\frac{5}{8}$ ◯ $\frac{2}{4}$

11.

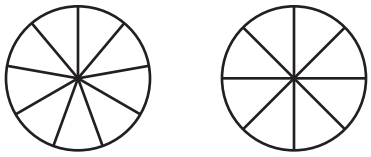

$\frac{4}{9}$ ◯ $\frac{4}{8}$

12.

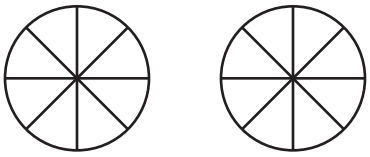

$\frac{7}{8}$ ◯ $\frac{1}{8}$

 ©Teacher Created Resources

Name: _____

Fill in the bubble beside the correct answer to each problem.

1. $\frac{9}{11} - \frac{2}{11} =$

Ⓐ $\frac{2}{11}$ Ⓒ $\frac{7}{11}$
Ⓑ $\frac{5}{11}$ Ⓓ $\frac{9}{11}$

2. $\frac{3}{5} + \frac{2}{5} =$

Ⓐ $\frac{1}{10}$ Ⓒ $\frac{5}{5}$
Ⓑ $\frac{1}{5}$ Ⓓ $\frac{5}{10}$

3. $\frac{5}{8} + \frac{1}{8} =$

Ⓐ $\frac{4}{8}$ Ⓒ $\frac{6}{8}$
Ⓑ $\frac{1}{16}$ Ⓓ $\frac{6}{16}$

4. $\frac{2}{3} - \frac{1}{3} =$

Ⓐ $\frac{1}{3}$ Ⓒ 1
Ⓑ $\frac{1}{6}$ Ⓓ 3

5. $\frac{7}{12} - \frac{6}{12} =$

Ⓐ $\frac{1}{24}$ Ⓒ $\frac{13}{12}$
Ⓑ $\frac{1}{12}$ Ⓓ $\frac{13}{24}$

6. $\begin{array}{r} \frac{11}{13} \\ -\ \frac{5}{13} \\ \hline \end{array}$

Ⓐ $\frac{7}{13}$ Ⓒ $\frac{4}{13}$
Ⓑ $\frac{16}{13}$ Ⓓ $\frac{6}{13}$

7. $\begin{array}{r} \frac{6}{7} \\ -\ \frac{2}{7} \\ \hline \end{array}$

Ⓐ $\frac{4}{7}$ Ⓒ $\frac{4}{14}$
Ⓑ $\frac{8}{7}$ Ⓓ $\frac{12}{14}$

8. $\begin{array}{r} \frac{7}{8} \\ -\ \frac{4}{8} \\ \hline \end{array}$

Ⓐ $\frac{1}{8}$ Ⓒ $\frac{11}{8}$
Ⓑ $\frac{3}{8}$ Ⓓ 8

9. $\begin{array}{r} \frac{2}{10} \\ +\ \frac{1}{10} \\ \hline \end{array}$

Ⓐ $\frac{1}{10}$ Ⓒ $\frac{3}{10}$
Ⓑ $\frac{3}{7}$ Ⓓ $\frac{1}{8}$

10. $\begin{array}{r} \frac{4}{8} \\ +\ \frac{3}{8} \\ \hline \end{array}$

Ⓐ $\frac{7}{8}$ Ⓒ $\frac{1}{2}$
Ⓑ $\frac{2}{8}$ Ⓓ $\frac{1}{8}$

 ©Teacher Created Resources